Make a number Using Subtractions

Plate 1

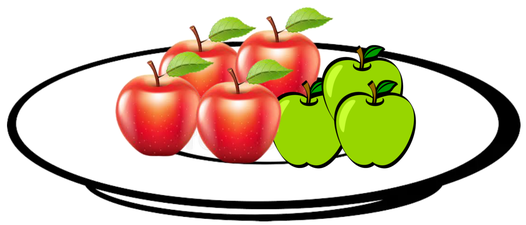

7 apples

Plate 2

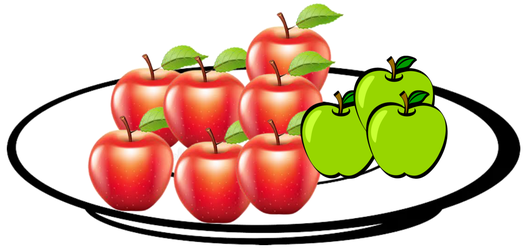

10 apples

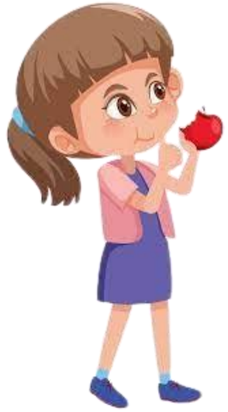

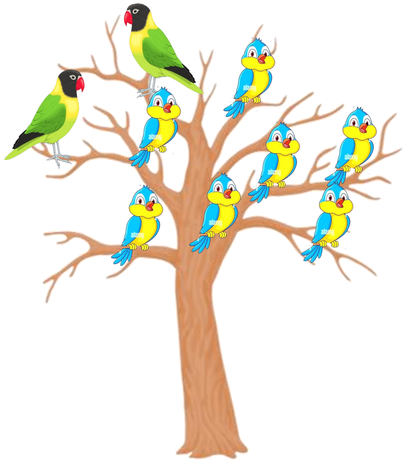

This girl is going to eat all the red apples. How many green apples will be left on both plates?

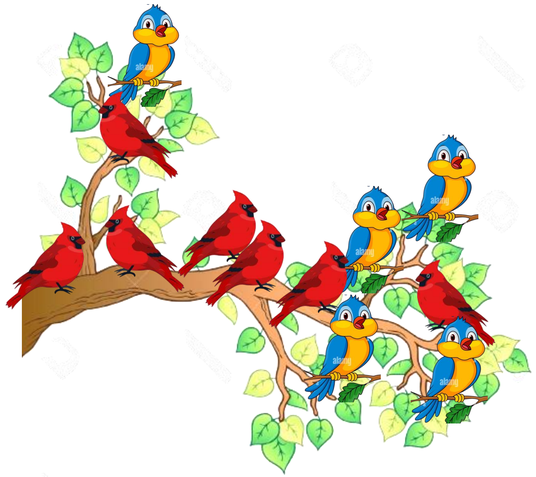

2 birds flew away. How many birds will be left?

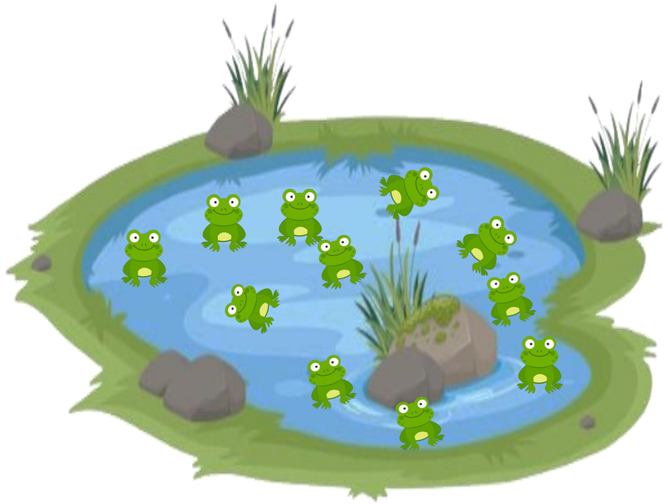

5 birds flew away. How many birds will be left?

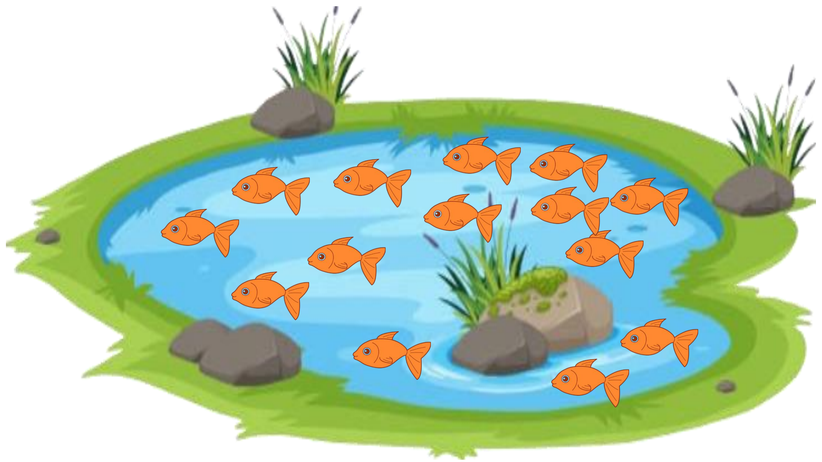

One frog left the pond. How many frogs will remain in the pond?

After 4 fish died, how many fish were left?

How many eggs will be left after hatching?

Hen 1

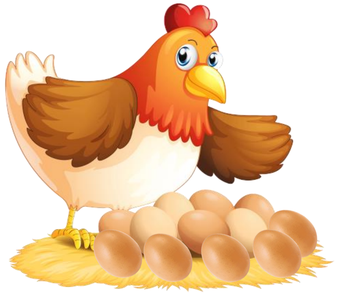

12 eggs

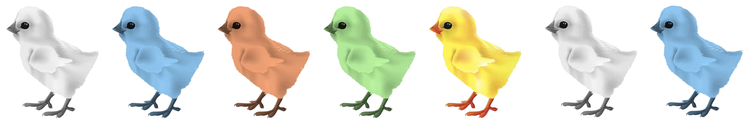

7 chicks

12 – 7 = ?

Hen 2

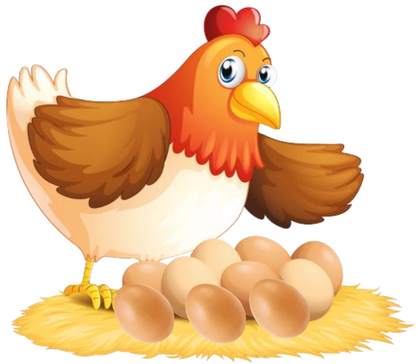

10 eggs

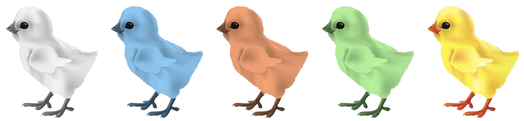

5 chicks

10 – 5 = ?

Make the number 15

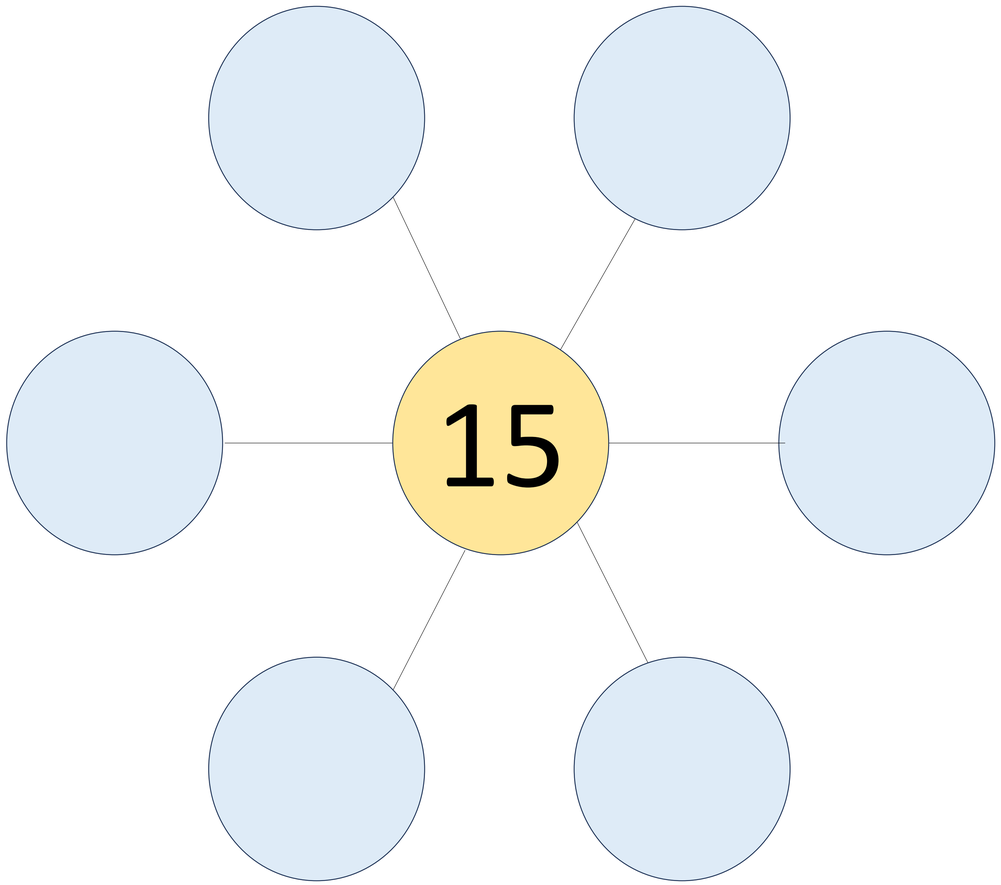